Year 3 – Math homework – Money

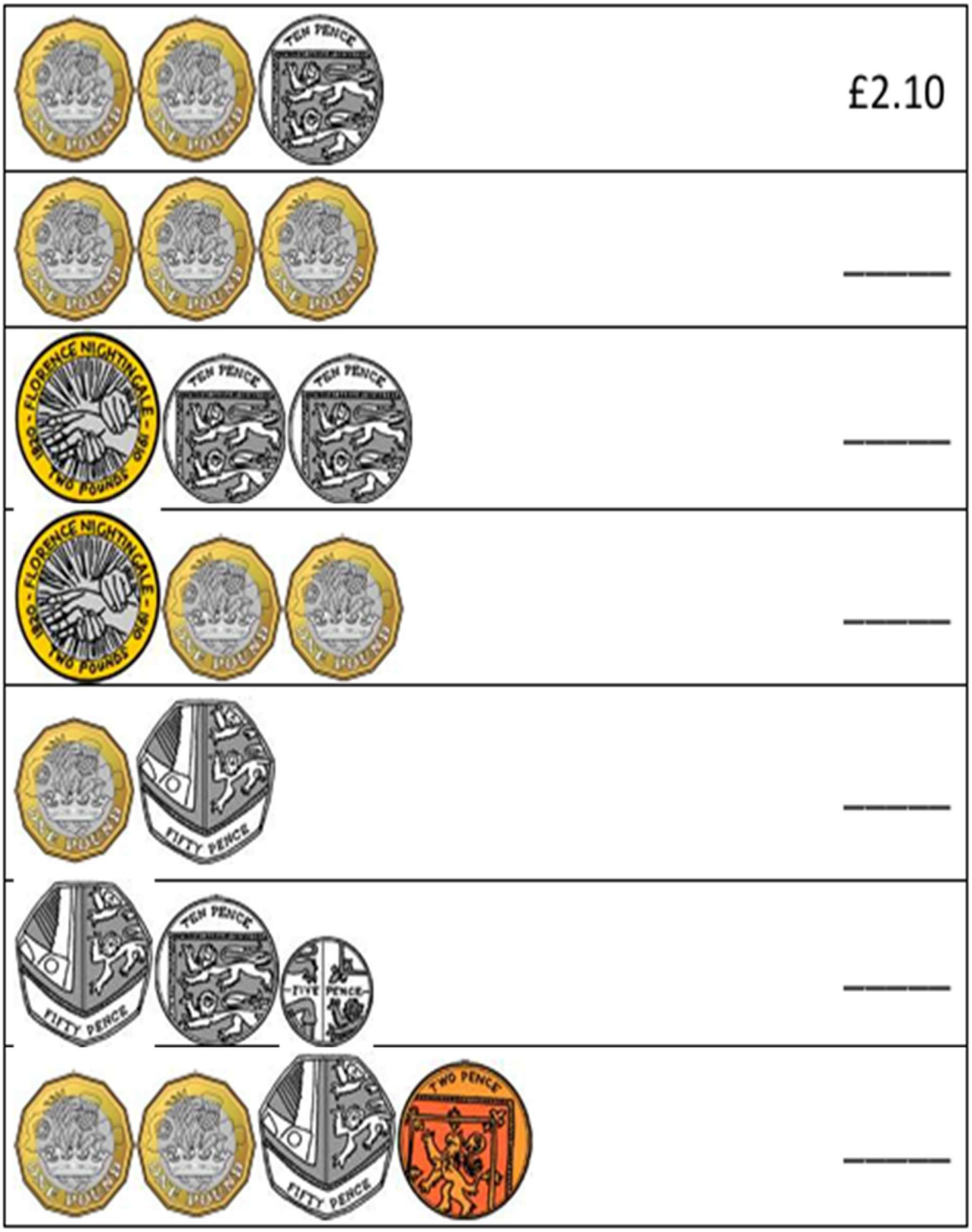

Count the money to £5

Write the total amount of money at the end of each row.

Year 3 – Math homework – Money

Who has the most money?

Extension – Draw your own coins below the final box, to create the total £9.99 😊

Work out how much money is in each box, then use the correct symbol: >, < or = to show whether Newton or Quadra has the most money.

Newton 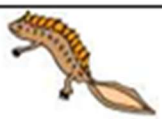	Symbol	Quadra 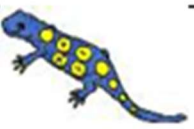
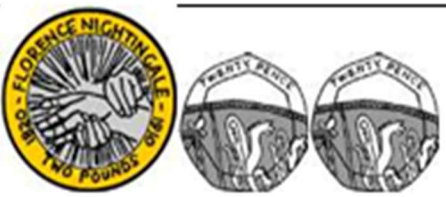 £2.40	<	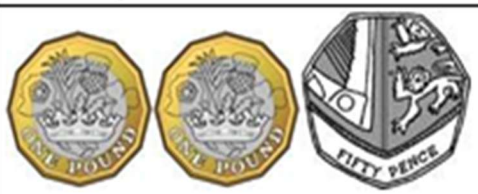 £2.50
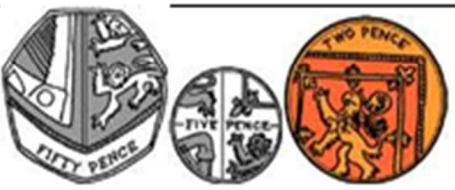		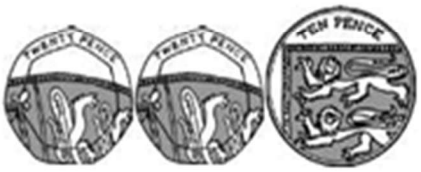
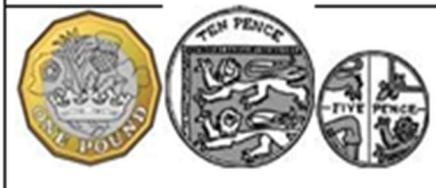		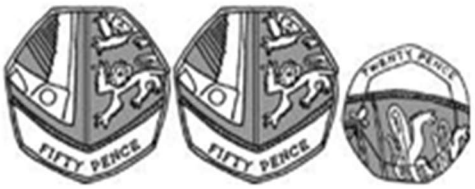
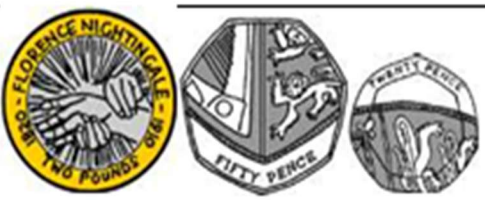		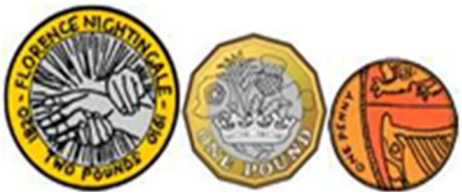
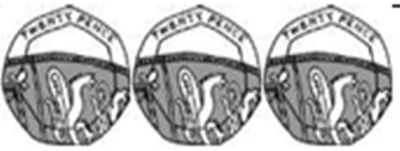		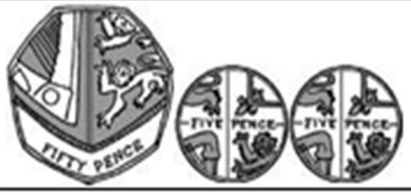