Year 3 homework

LO: I can identify 3D shapes and their properties

	Name of shape	**Number of faces**	**Number of vertices (corners)**	**Number of edges**
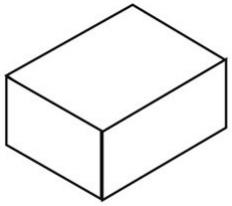				
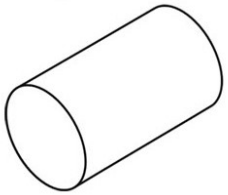				
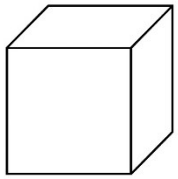				
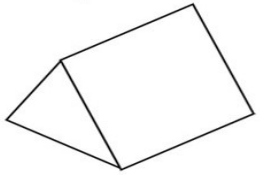	Triangular _____			
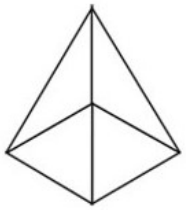	Square-based _____			